Symmetry

1. Define line of symmetry and give an illustration.

Is the dotted line a line of symmetry? Yes or no?

2. 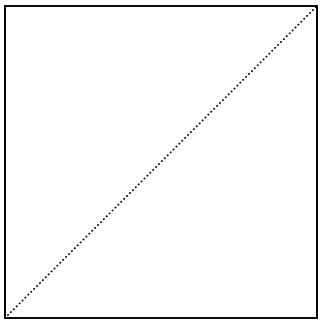

3. 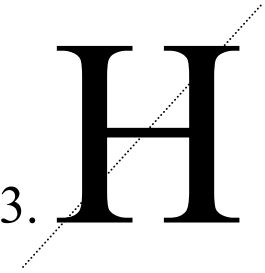

4. 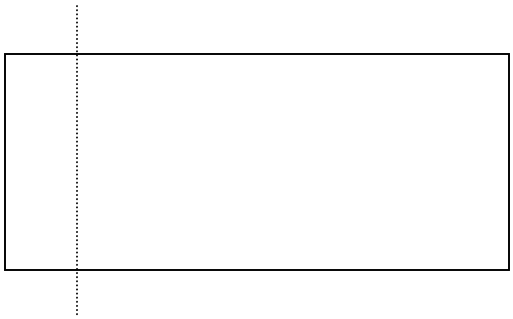

5. 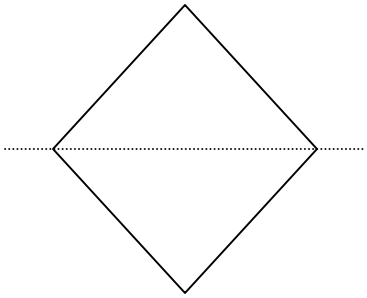

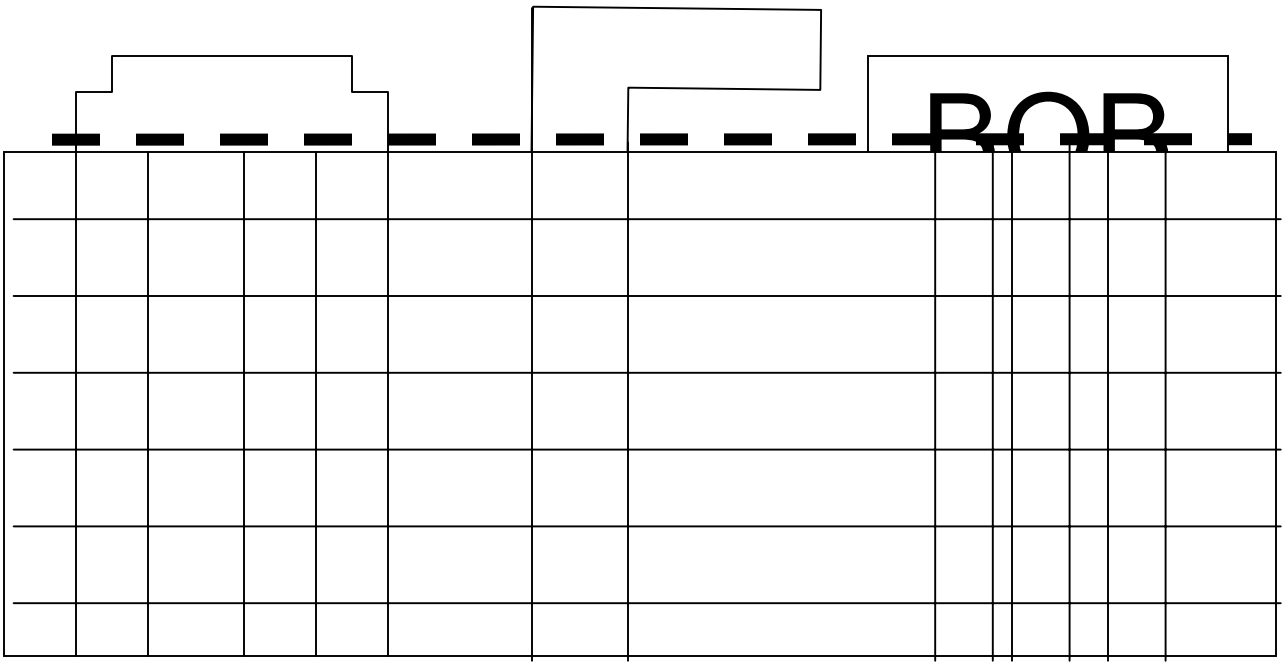

On the grid below the figure, draw the figure, line of symmetry and the other half of the figure.